# Welcome back to Home schooling Year One! ☺

As always, it is not necessary to print out all of these slides so please read them through carefully so you can decide exactly which are needed as a paper copy.

Thank you.

## Session 1

OMS:

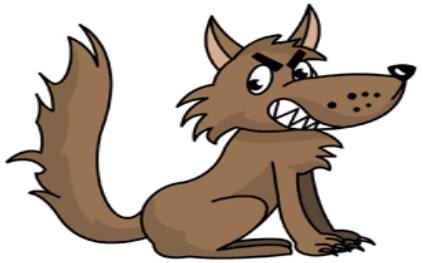

# What's the time Mr Wolf?

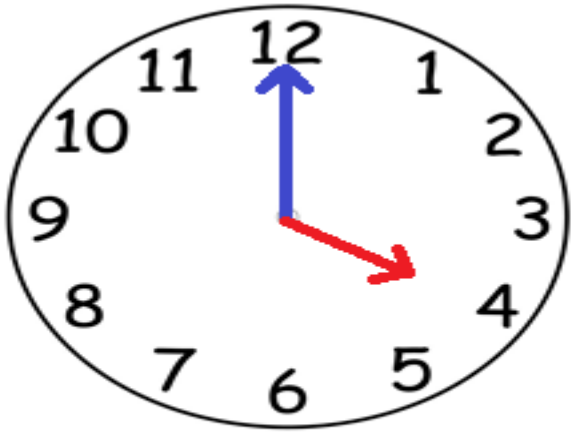

☐ o'clock

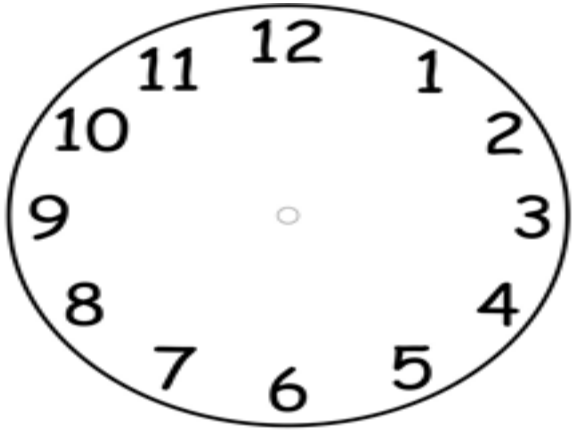

11 o'clock

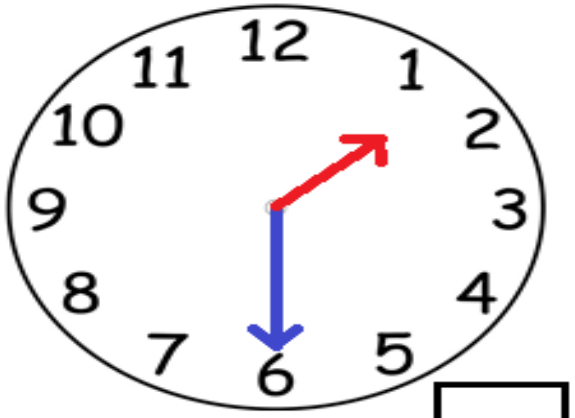

Half past ☐

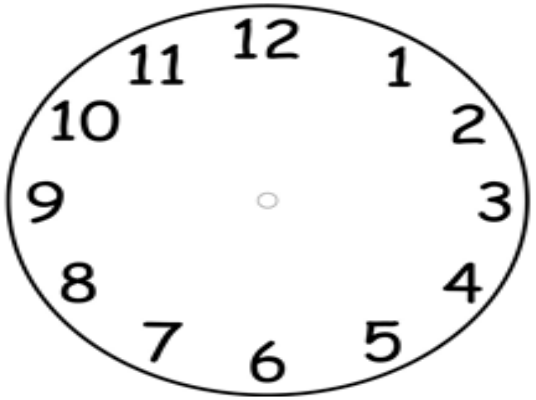

Half past 8

Read the time to the hour and half past – Play the game (level 2)

https://mathsframe.co.uk/en/resources/resource/116

Do you know what this sign means?

$$\div$$

Do you know what this sign means?

shared by

divide

÷

split between

# WALT: Solve one-step problems involving division, by calculating the answer using concrete objects

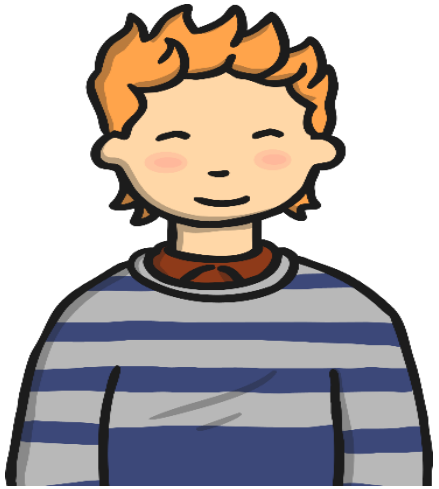

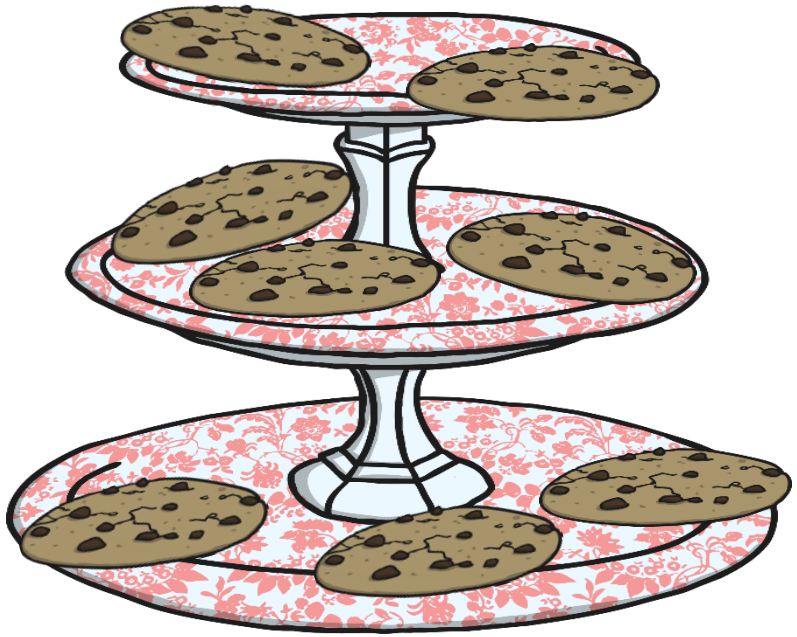

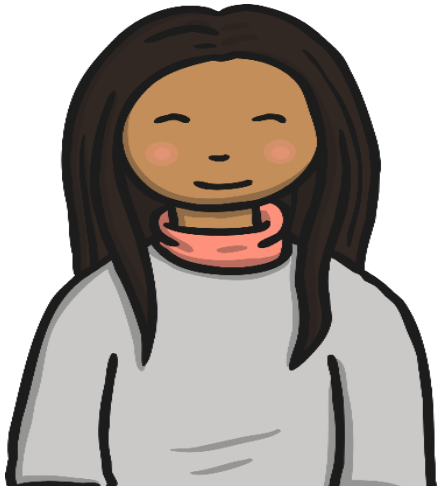

Share the 8 cookies equally between the children. How many cookies do Bobby and Serena get each?

(TIP: Draw 2 large circles and use 8 cubes/marbles/pieces of pasta to share between them)

Bobby

Serena

8 ÷ 2 =

# WALT: Solve one-step problems involving division, by calculating the answer using concrete objects

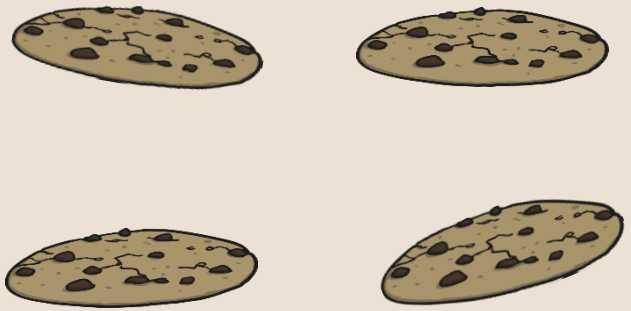

Share the 8 cookies equally between the children.

How many cookies do Bobby and Serena get each?

Bobby

$8 \div 2 = 4$

**Were you right?**

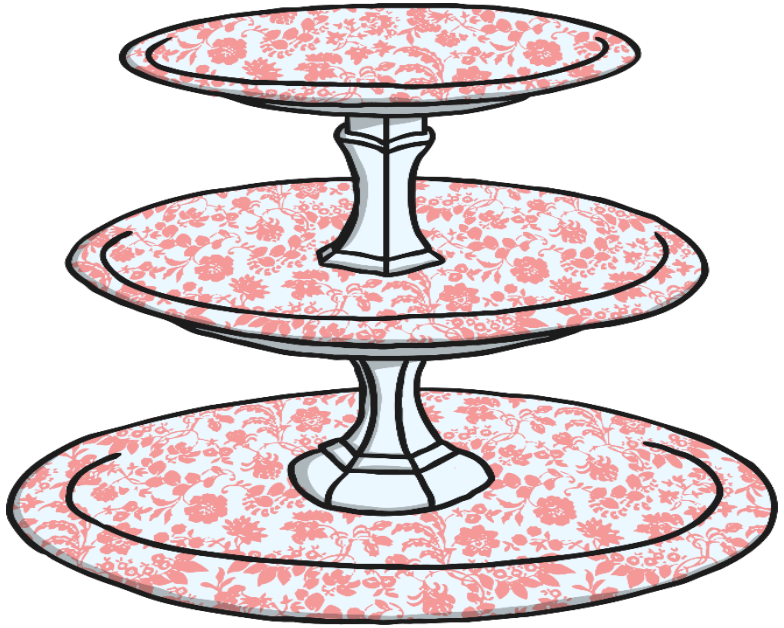

Serena

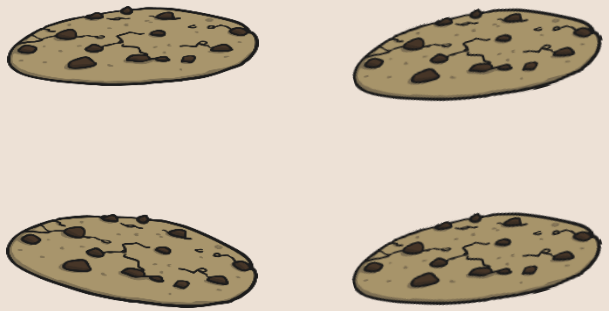

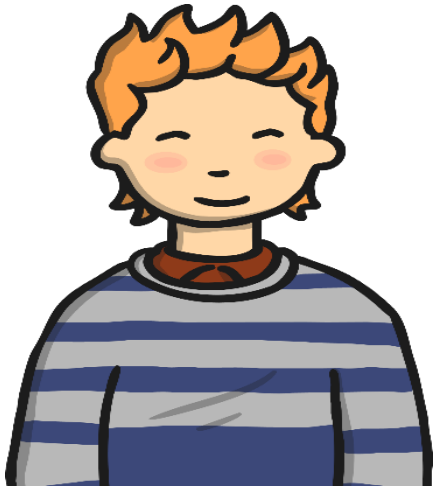

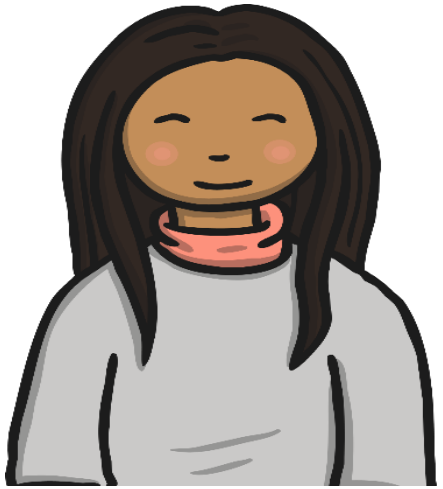

# Share 9 fish between the 3 tanks.

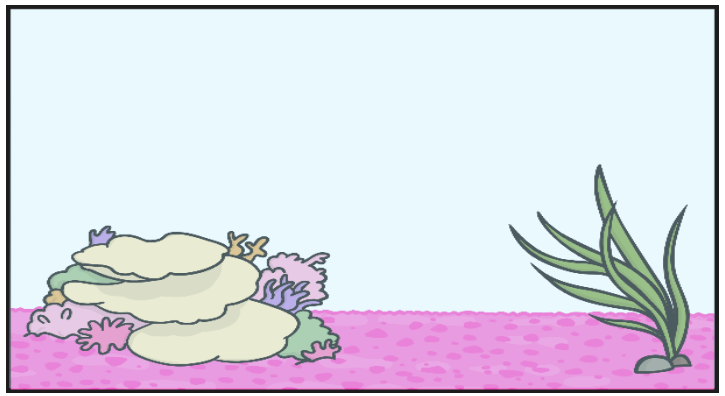

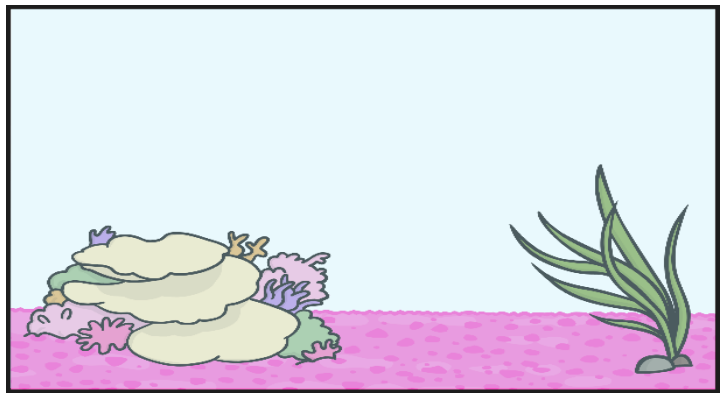

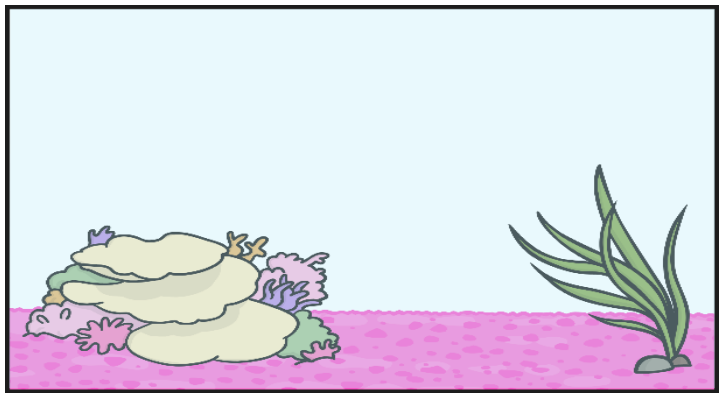

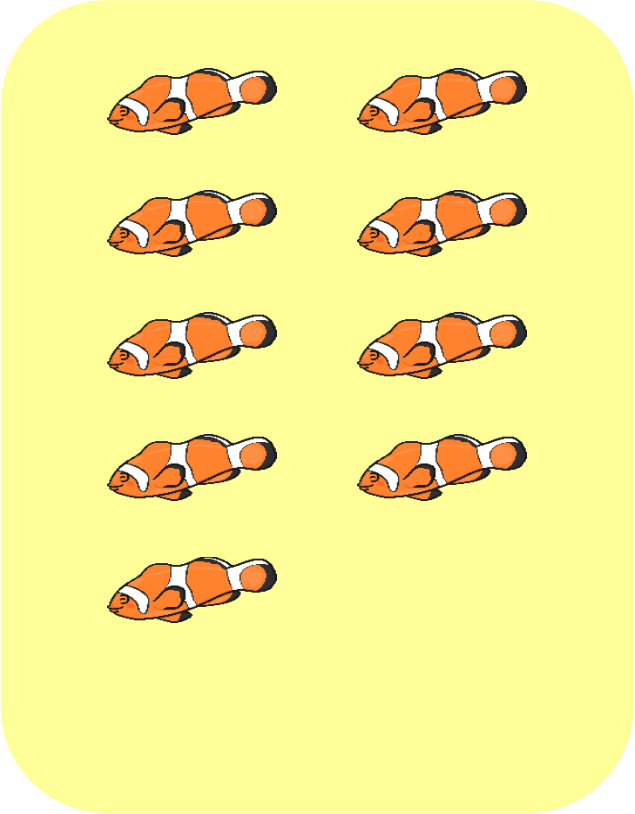

What could you draw on a piece of paper to help you? Have a go!

(TIP: Draw 3 large circles and use 9 cubes/marbles/pieces of pasta to share between them)

# Share 9 fish between the 3 tanks.

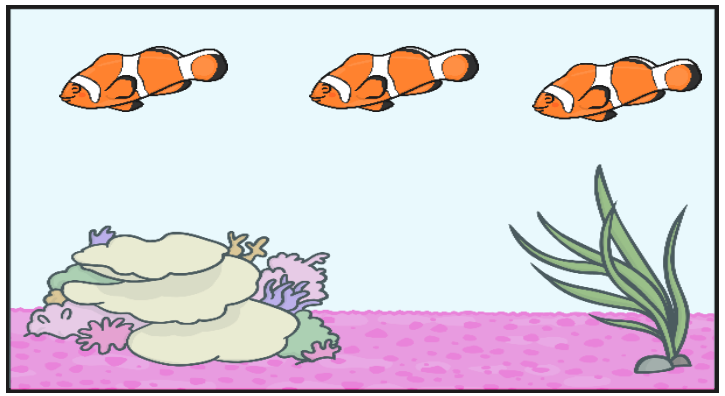

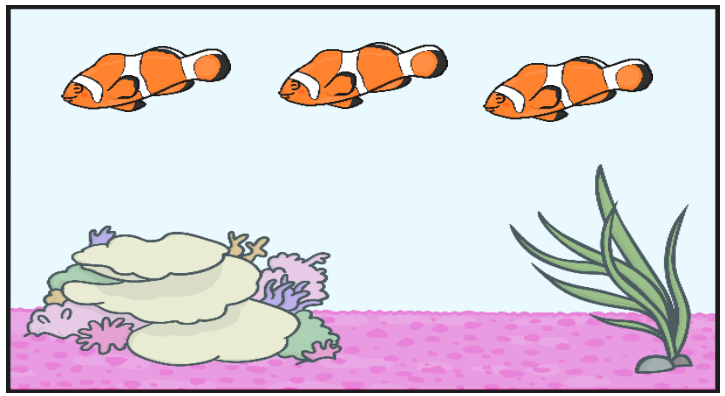

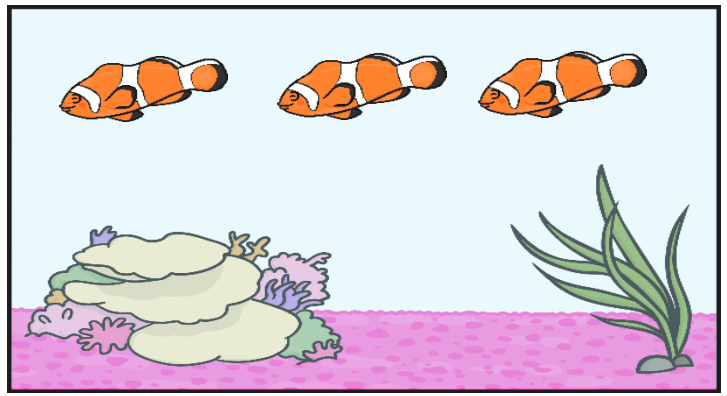

How many fish per tank?

$9 \div 3 = 3$

Were you right?

# Share 8 fish between the 4 tanks.

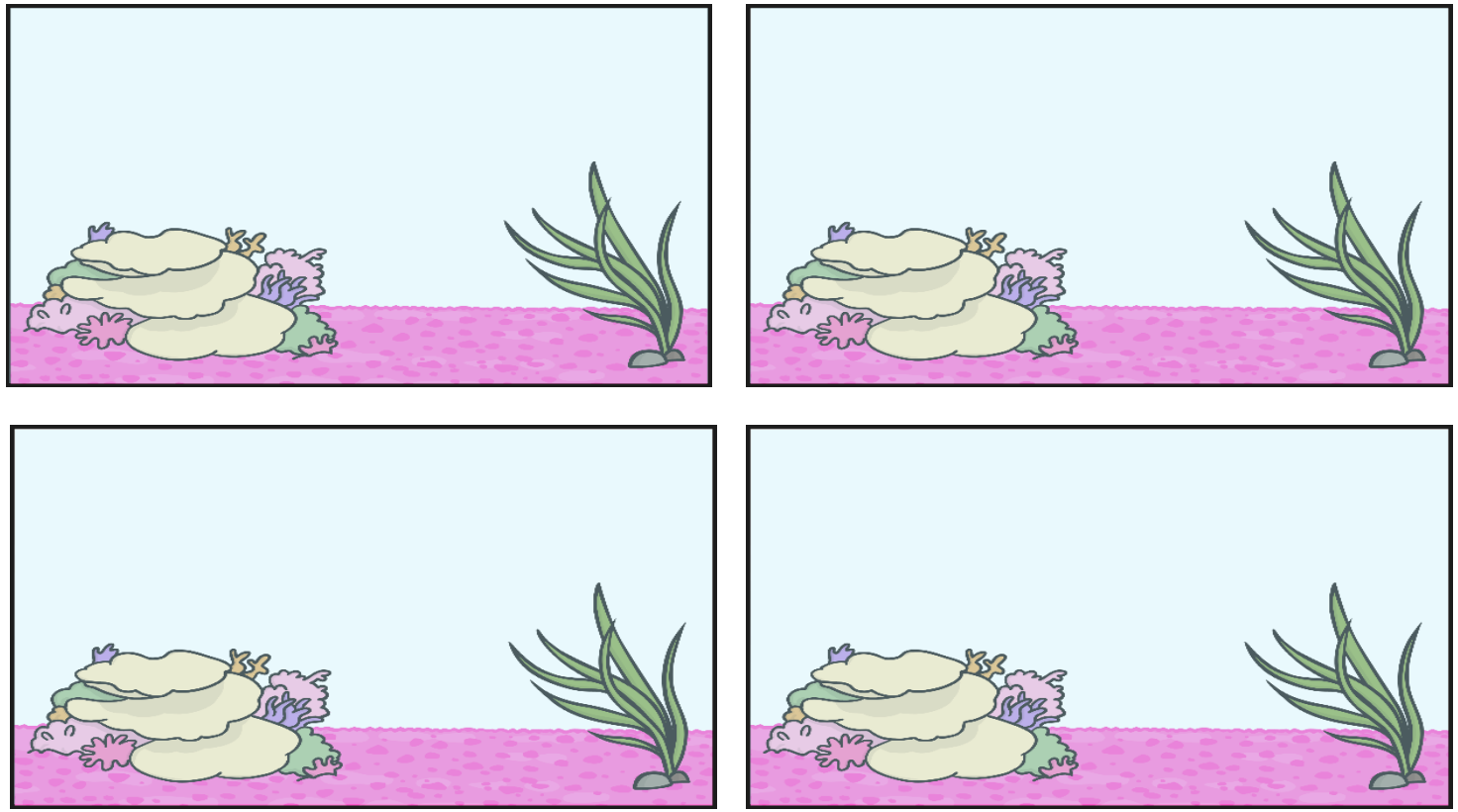

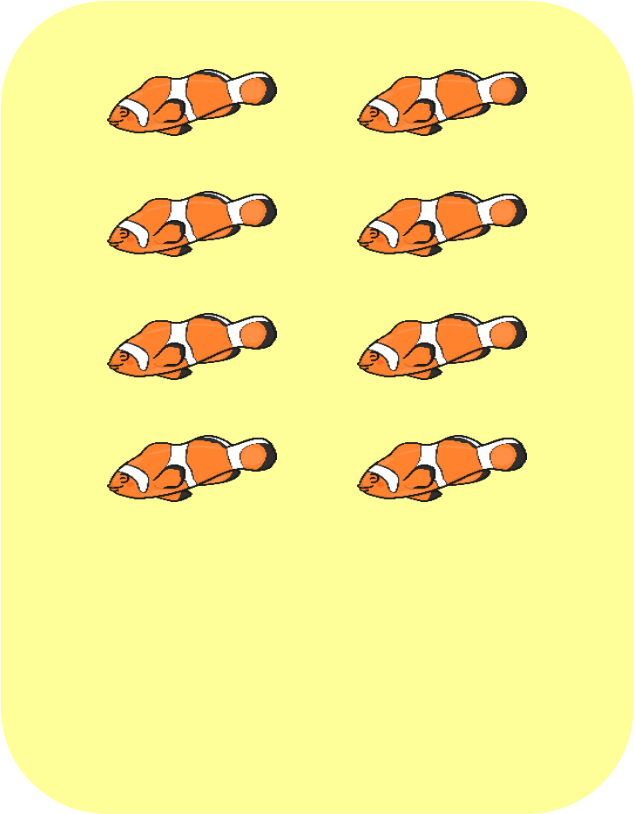

How many fish per tank? Have a go on your piece of paper!

(TIP: Draw 4 large circles and use 8 cubes/marbles/pieces of pasta to share between them)

# Share 8 fish between the 4 tanks.

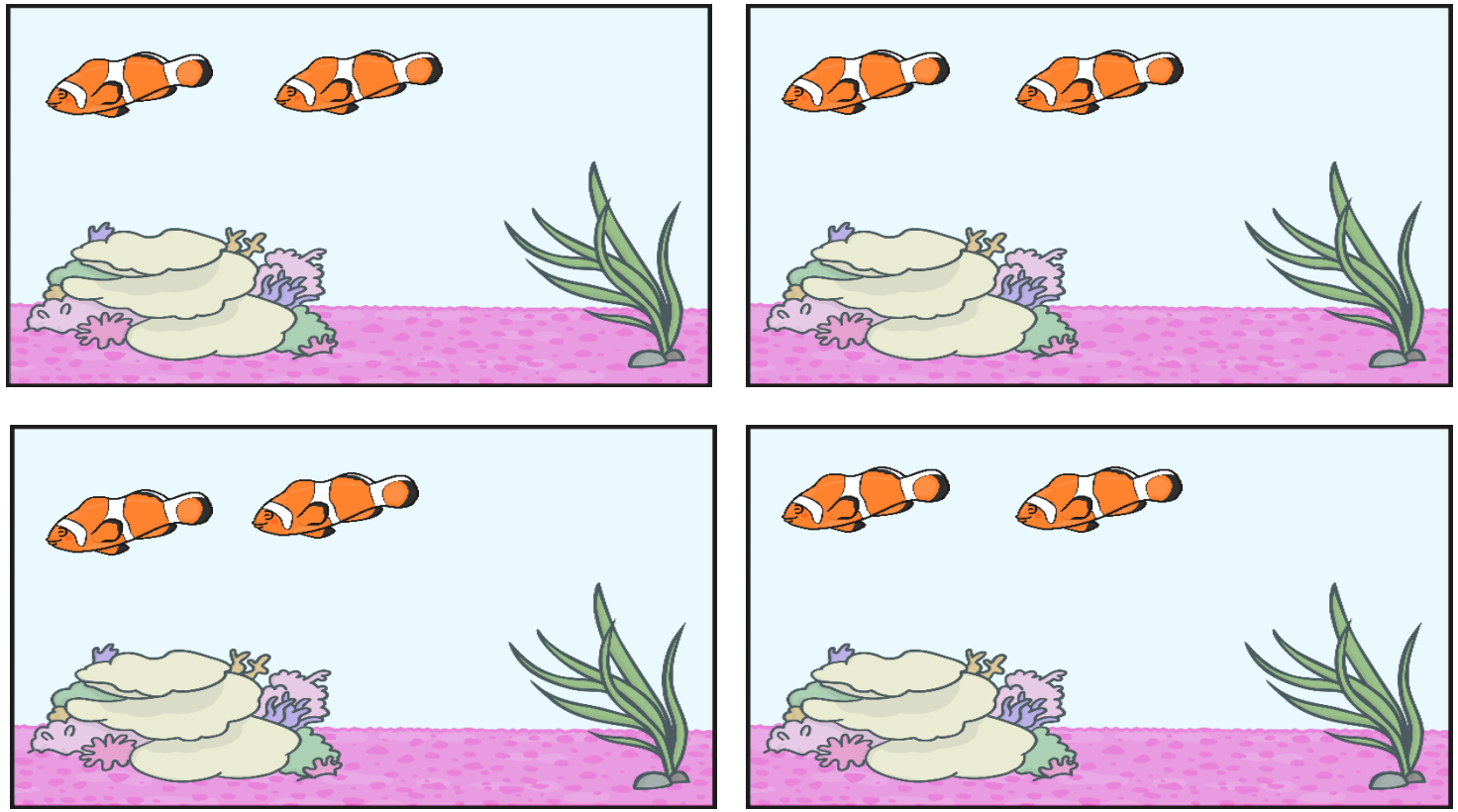

How many fish per tank?

$8 \div 4 = 2$

Were you right?

(TIP: Draw 2 large circles and use 10 cubes/marbles/pieces of pasta to share between them)



# Share 10 strawberries between Anne and Sanjeev.

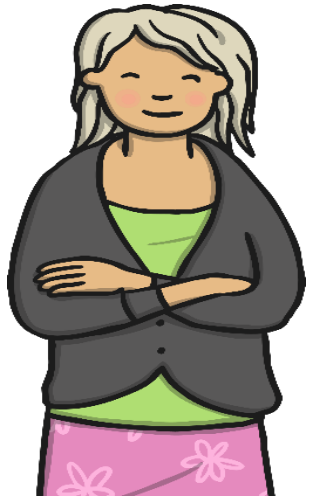

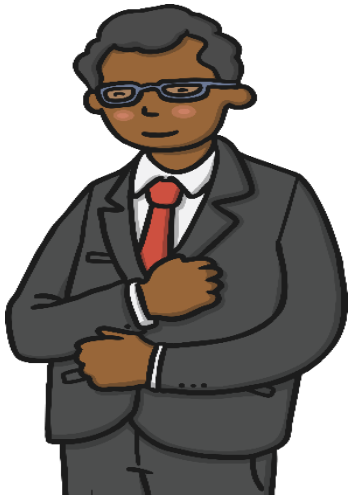

How many strawberries per person?

Anne

How do you write the sum?

Sanjeev

# Share 10 strawberries between Anne and Sanjeev.

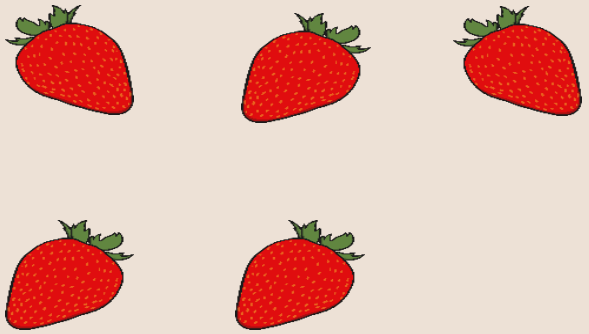

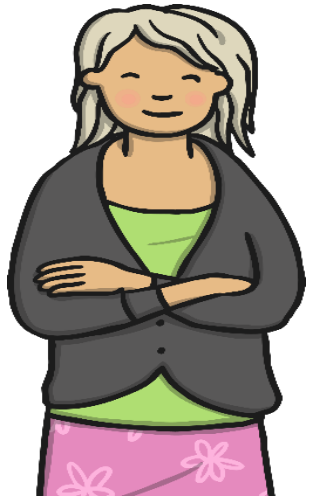

How many strawberries per person?

Anne

How do I write the sum?

$10 \div 2 = 5$

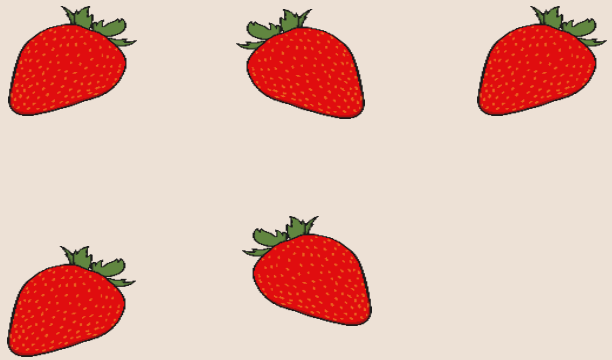

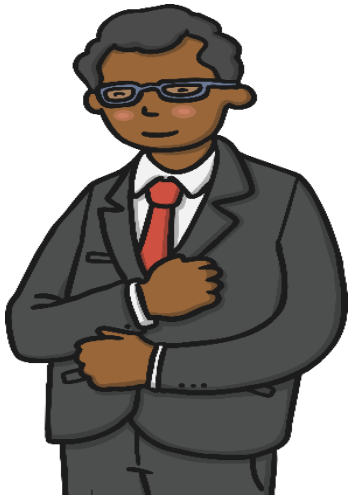

**Were you right?**

Sanjeev

**WALT: Solve one-step problems involving division, by calculating the answer using concrete objects.**

You will need 12 cubes/pieces of pasta! (Hexagon group you will need 18)

Choose a digit card from the next slide-this tells you how many you are sharing with.

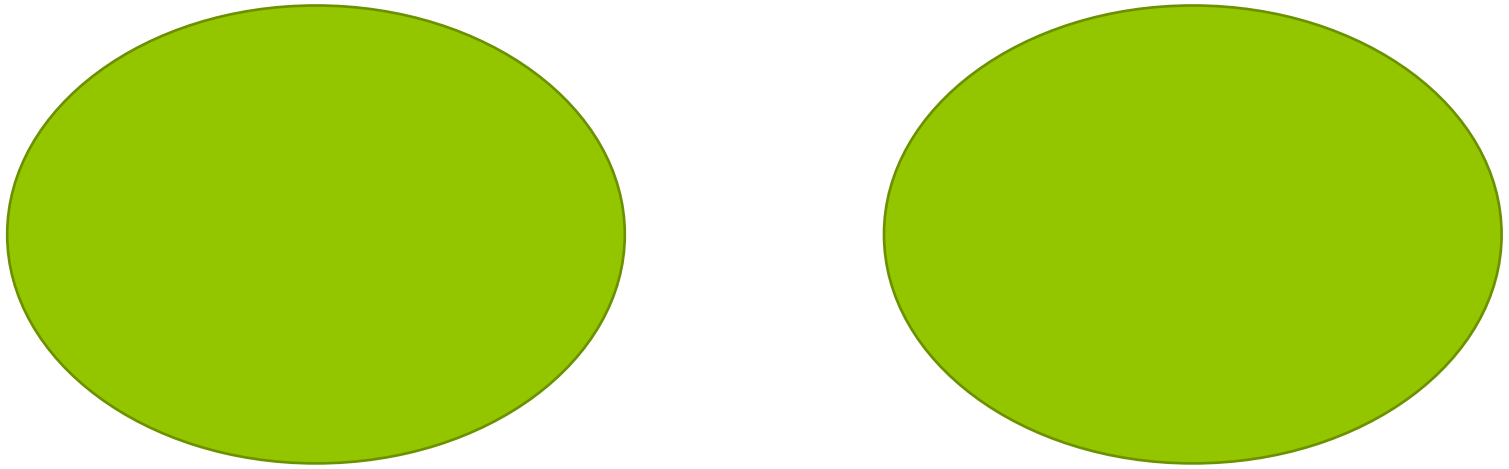

Draw your part whole model (circles)

Share your cubes/pieces of pasta

Write your sum and the answer.

**e.g.** 12 ÷ 2 =

Share 12 cubes/pieces of pasta between the numbers below.

2 3 4 6

Share 18 cubes/pieces of pasta between the numbers below.

2 3 6 9

## Plenary:

Months of the year song.

https://www.youtube.com/watch?v=5enDRrWyXaw

## Possible challenges:

*Write the months.

*Which month comes before/after ..... ?

*Which month might you go snow balling in etc ... ?

*Name the 4 seasons.